Name: _____ Period: _____ Date: _____

In each exercise below, find the unknown (labeled) angles.

Please use your parallel lines cut by transversal relationships and any other theorems you know.

(alternate interior/exterior, corresponding, same side interior, linear pair, vertical, triangle sum)

1.

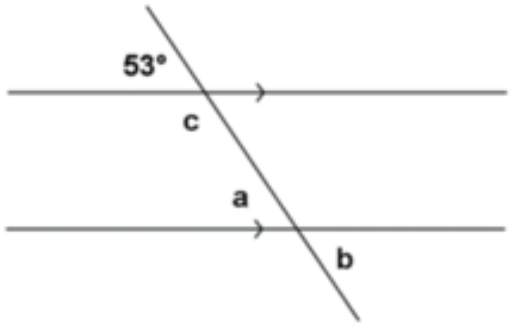

2.

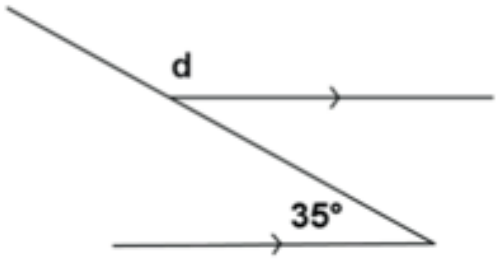

3.

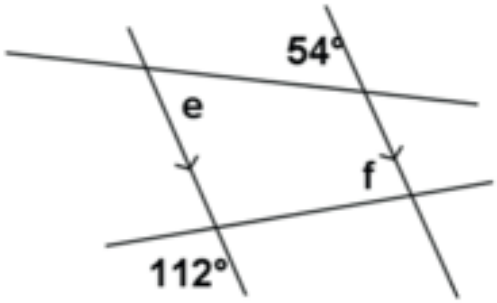

4.

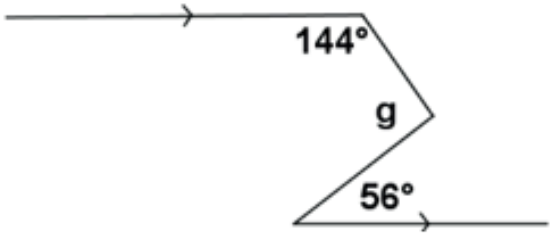

5.

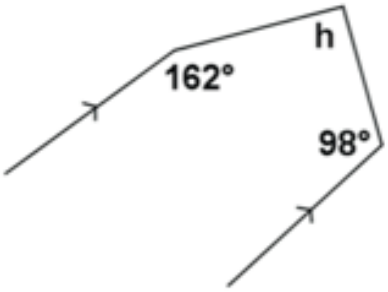

6.

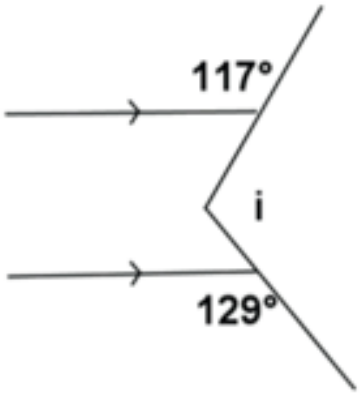

7.

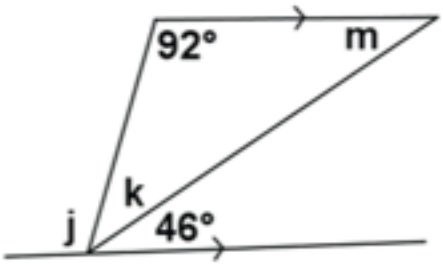

8.

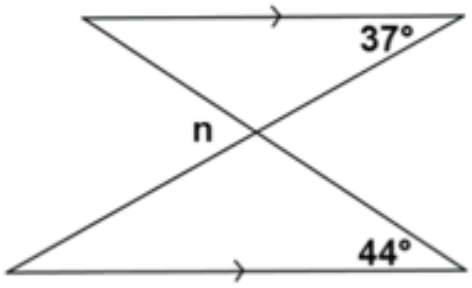

9.

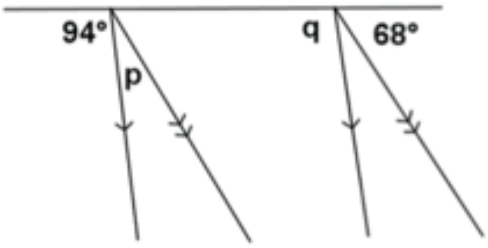

10.

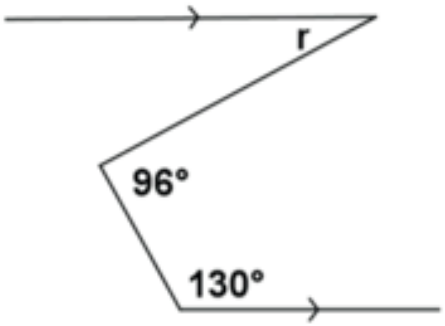