For each problem:

- sketch the net

- calculate and label any necessary dimensions

- Find the surface area of the figure.

1. 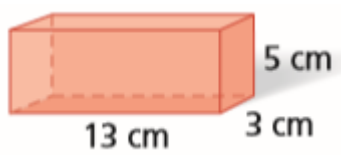	2. 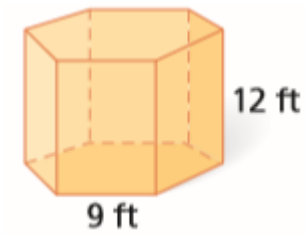	3. 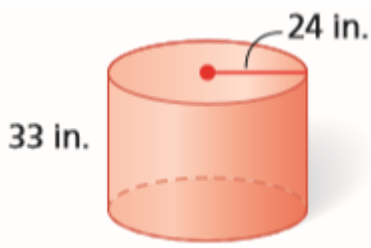
4. 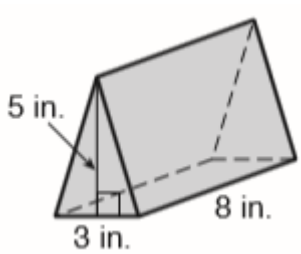	5. 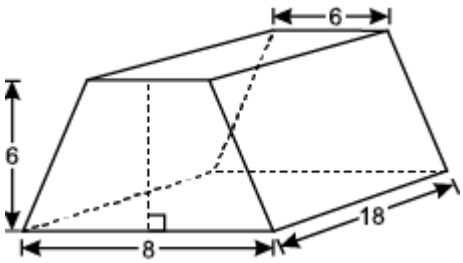	6. 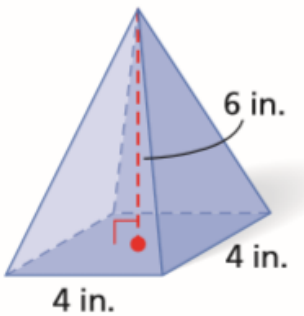
7. 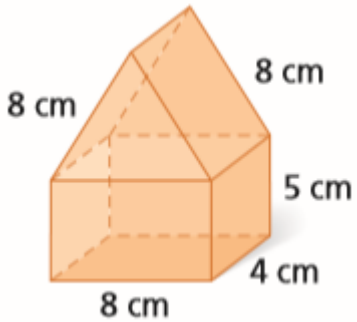		