Review Angles Name:_____

1.

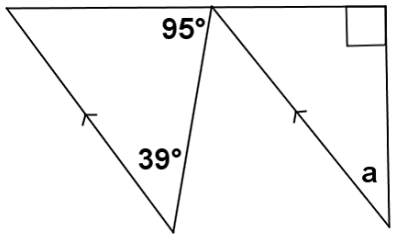

Solve for m∠a.

2.

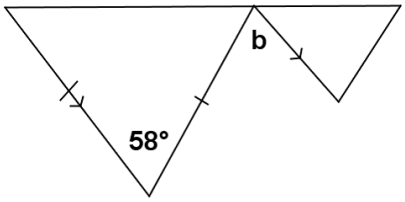

Solve for m∠b

3.

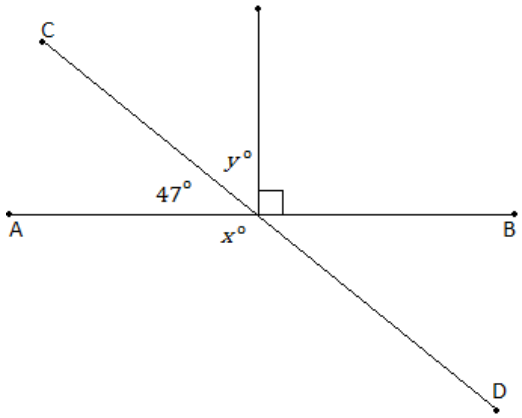

Solve for x and y.

4.

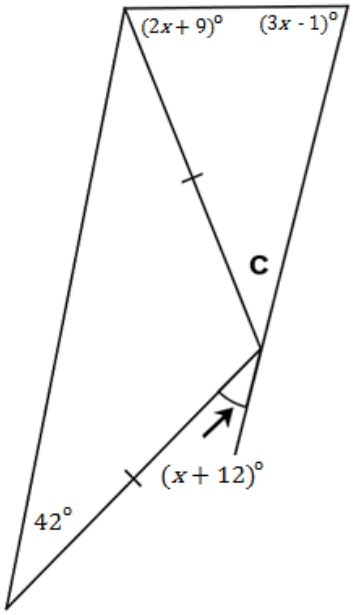

Solve for m∠C

5.

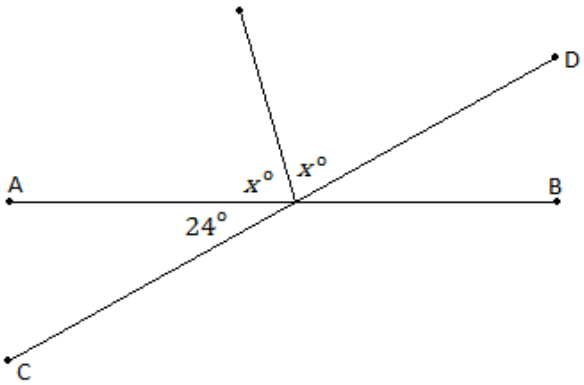

Solve for x.