Precalc- Special Right Triangles Name: _____ Date: _____ Per: _____

Find the missing sides and show work for any calculations. Give answers in simplified radical form.

1.

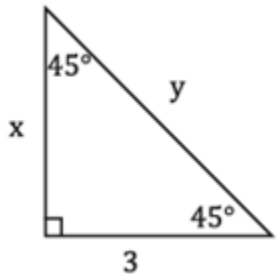

2.

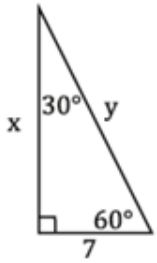

3.

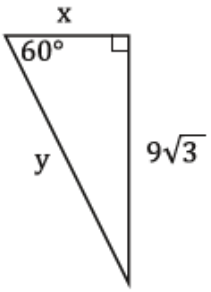

4.

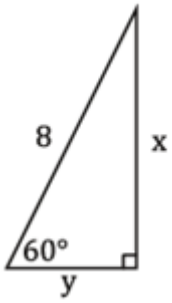

5.

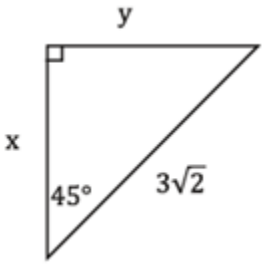

6.

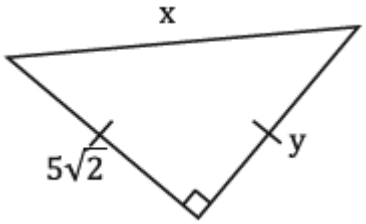

7.

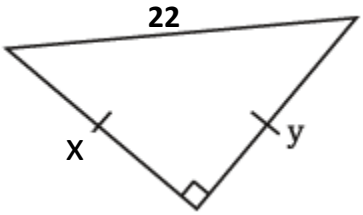

8.

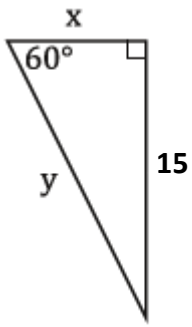

9.

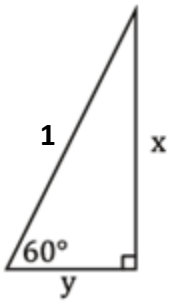

10.

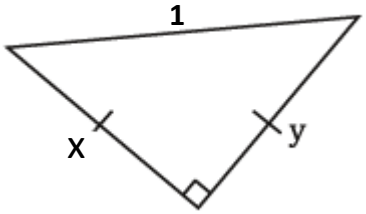

#9 and #10 are important for the upcoming unit circle.